DATE: NAME:

TOPIC 2.1	Activity: Know Your Safety Icons	BLM 2.1-3

Activity

Know Your Safety Icons

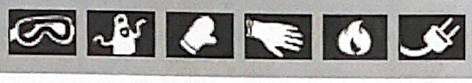

What do you think these six safety icons mean? Make a prediction for each, and then read Safety in Your Science Classroom on pages xiv–xvii to find out.

Provide the meaning of each safety icon in the table below.

1. 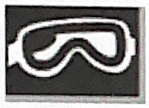	
2. 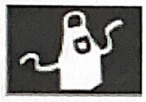	
3. 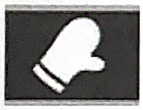	
4. 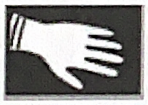	
5. 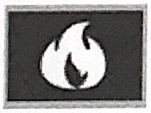	
6. 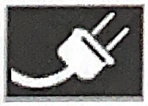	

Copyright © 2016 McGraw-Hill Education
978-1-25-965141-0